Fractions

Source : Méthode Heuristique des Maths

JE PROGRESSE	COMPÉTENCE	CODE
F2	J'écris et je représente des fractions simples.	

Nombre de réussites	10	7 à 9	3 à 6	< 3
Code de validation				

1	2	3	4	5
6	7	8	9	10

Les différentes représentations d'une fraction

Numérateur :
Nombre de parts coloriées

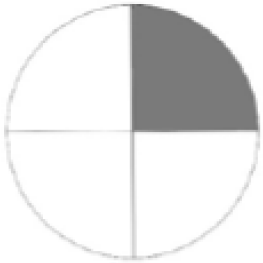

$$\frac{1}{4}$$

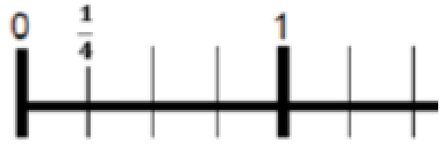

un quart

Dénominateur :
En combien de parts on partage

Nombre de réussites	5	3 ou 4	2	< 2
Code de validation				

F2

Fractions

1

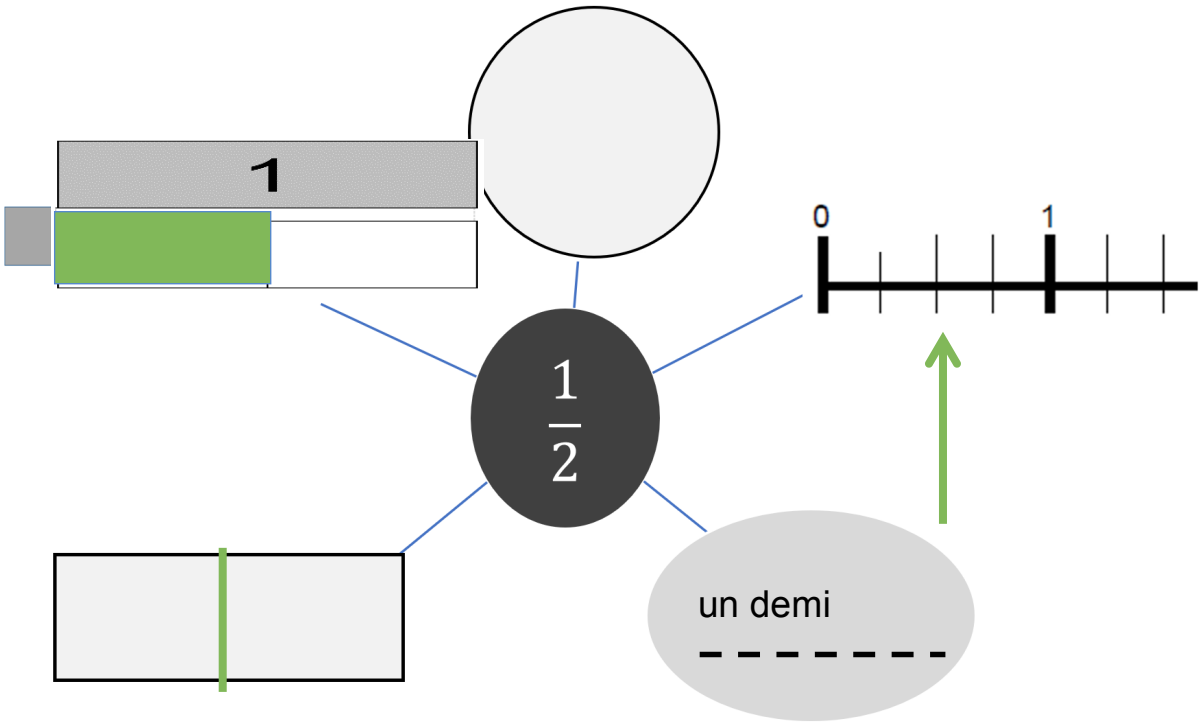

+

Nombre de réussites	4	3	2	< 2
Code de validation				

F2

Fractions

2

Colorie les fractions demandées :

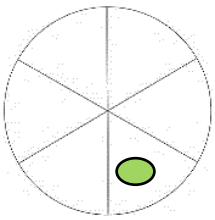

$\frac{1}{6}$

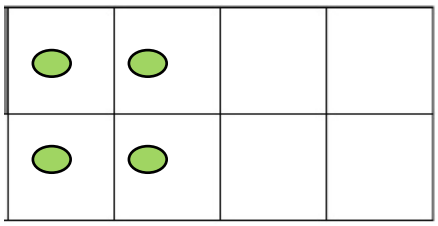

$\frac{4}{8}$

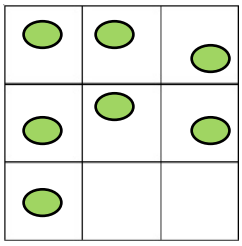

$\frac{7}{9}$

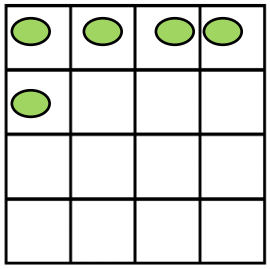

$\frac{5}{16}$

Nombre de réussites	5	3 ou 4	2	< 2
Code de validation				

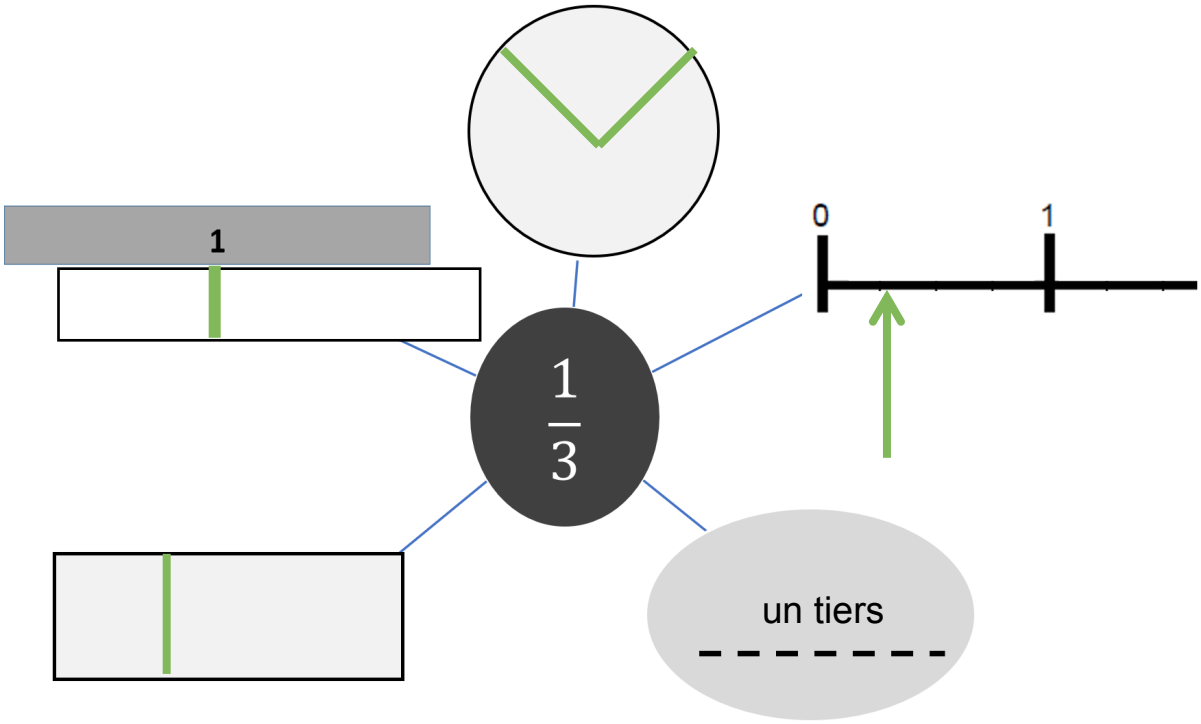

F2	Fractions	3

Nombre de réussites	2	1	< 1
Code de validation			

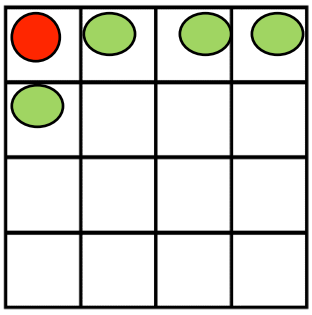

F2	Fractions	4

Sur la figure : colorie $\frac{1}{16}$ du carré en rouge + colorie $\frac{4}{16}$ en vert :

Nombre de réussites	2	1	< 1
Code de validation			

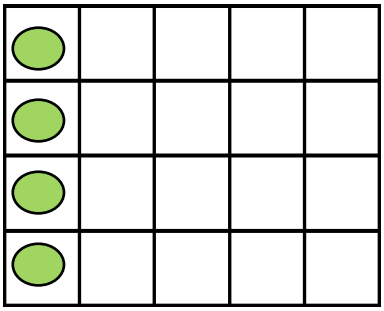

F2	Fractions	5

Partage ce rectangle en 5 parties égales et colorie alors $\frac{1}{5}$ du rectangle :

Nombre de réussites	4	3	2	< 2
Code de validation				

F2	Fractions	6

Colorie les fractions demandées :

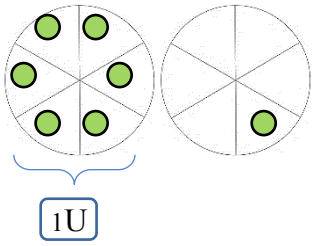

$\frac{7}{6}$

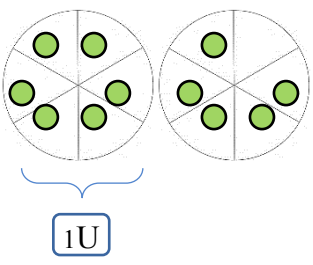

$\frac{11}{6}$

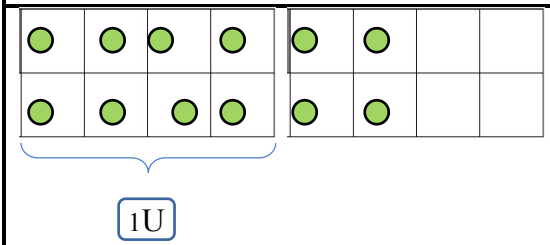

$\frac{12}{8}$

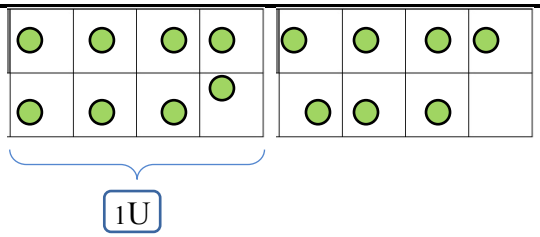

$\frac{15}{8}$

Nombre de réussites	2	1	< 1
Code de validation			

F2	Fractions	7

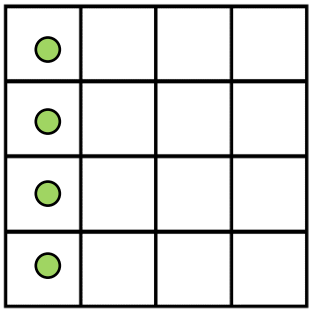

Partage ce carré en 4 parties égales et colorie alors $\frac{1}{4}$ du carré :

+

Nombre de réussites	5	3 ou 4	2	< 2
Code de validation				

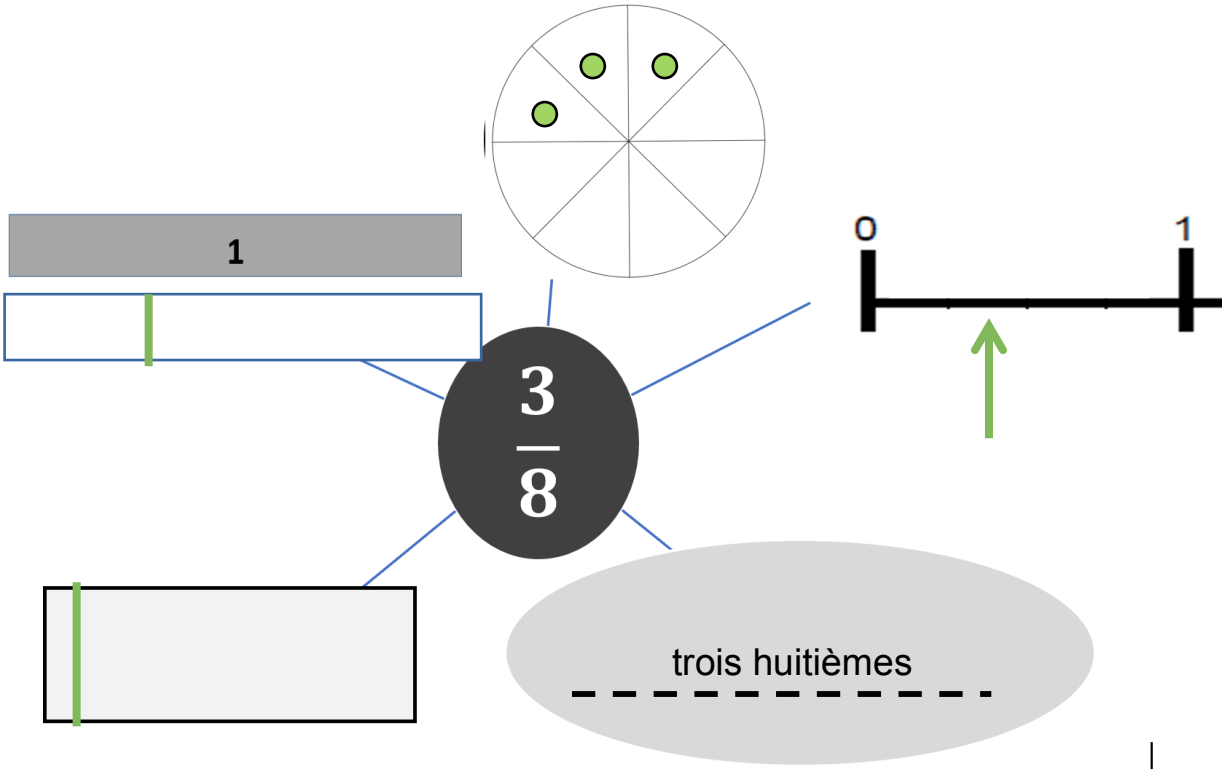

F2	Fractions	8

Nombre de réussites	2	1	< 1
Code de validation			

F2	Fractions	9

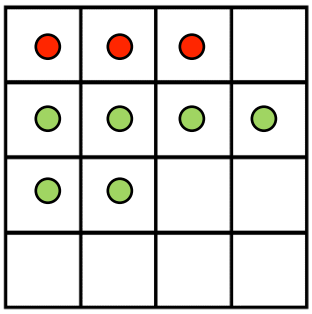

Sur la figure : colorie $\frac{3}{16}$ du carré en rouge et $\frac{3}{8}$ en bleu:

Nombre de réussites	3	2	1	< 1
Code de validation				

F2	Fractions	10

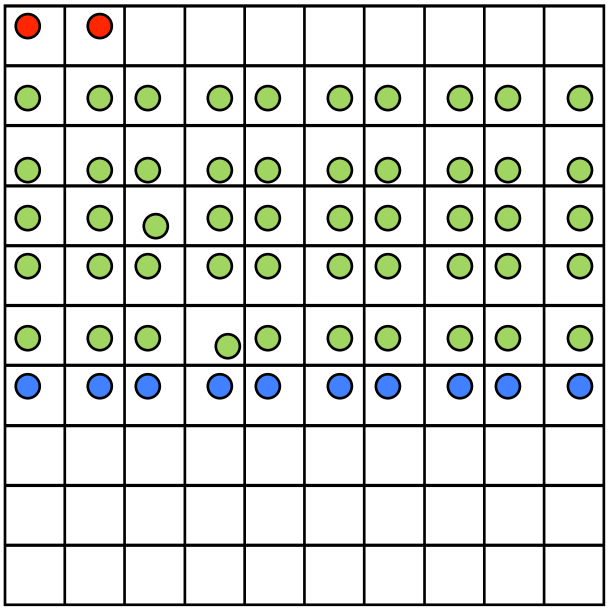

Sur la figure qui compte 100 cases :

colorie $\frac{2}{100}$ du carré en rouge + colorie $\frac{1}{2}$ en vert et $\frac{1}{10}$ en bleu:

Cm1/cm2

Exercices « EVALUATION»

E

Fractions CM1 - Corrigés

Nombre de réussites	13	De 9 à 12	De 4 à 8	< 4
Code de validation				

JE M'EVALUE	COMPÉTENCE	CODE
F2	J'écris et je représente des fractions simples.	

Exercice 1

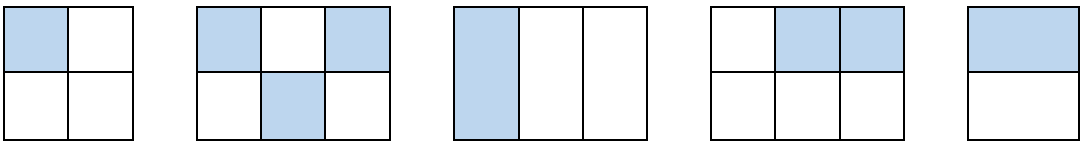

: Ecris la fraction qui correspond à la partie colorée.

$\frac{1}{4}$ $\frac{3}{6}$ $\frac{1}{3}$ $\frac{2}{6}$ $\frac{1}{2}$

Exercice 2

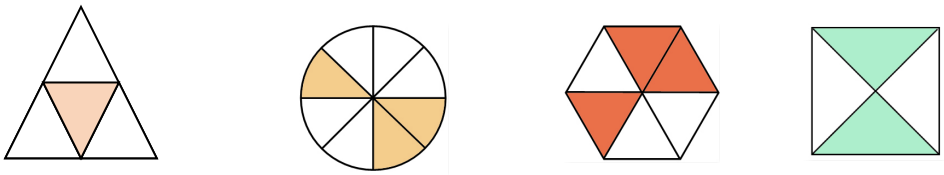

: Ecris la fraction qui correspond à la partie colorée.

$\frac{1}{4}$ $\frac{3}{8}$ $\frac{3}{6}$ $\frac{2}{4}$

Exercice 3

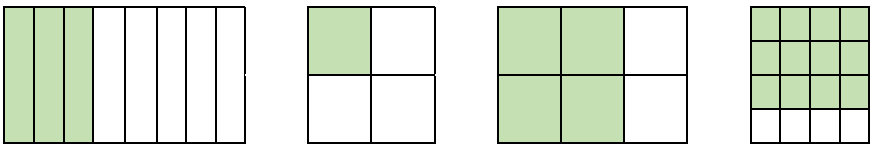

: Colorie dans chaque figure la partie qui correspond à la fraction.

$\frac{3}{8}$ $\frac{1}{4}$ $\frac{4}{6}$ $\frac{12}{16}$